Word Problems Scoot

3rd Grade

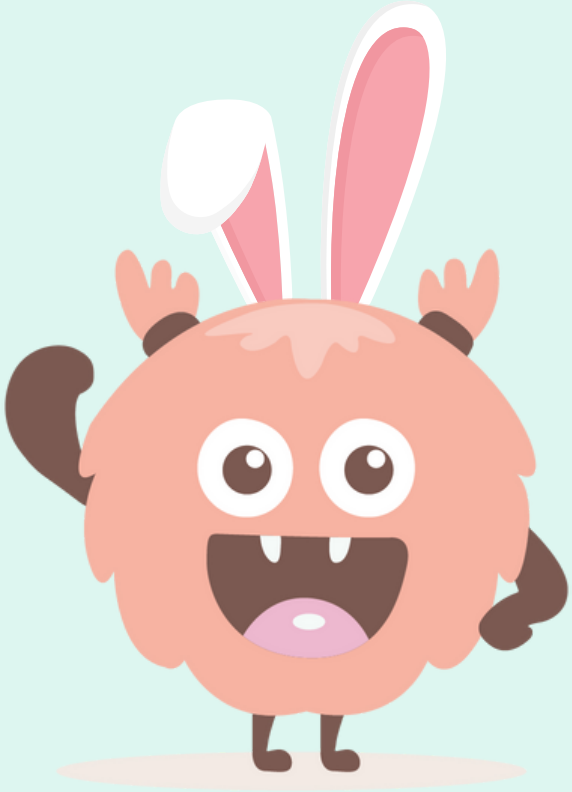

www.mathwordproblems.com

Word Problems Scoot

Hang the cards in different places. Give each student a recording sheet.
Students will start at their own desks (or an assigned spot) and answer the word problem on their task card, writing the answer in the corresponding box on the recording sheet.
They will continue to answer word problems and move around the room until they are done.
When your students are finished, they can practice 10 word problems at **www.mathwordproblems.com** for free. They can play a math game afterward!

Answers

A. 60 eggs
B. 40 Easter eggs
C. 80 Easter eggs
D. 320 dollars
E. 180 eggs
F. 484 Ester eggs
G. 340
H. 455 Easter eggs
I. 280 slices
J. 805 Easter eggs
K. 560
L. 40 boxes
M. 111 eggs
N. 180 dollars
O. 177 Easter eggs
P. 173 eggs

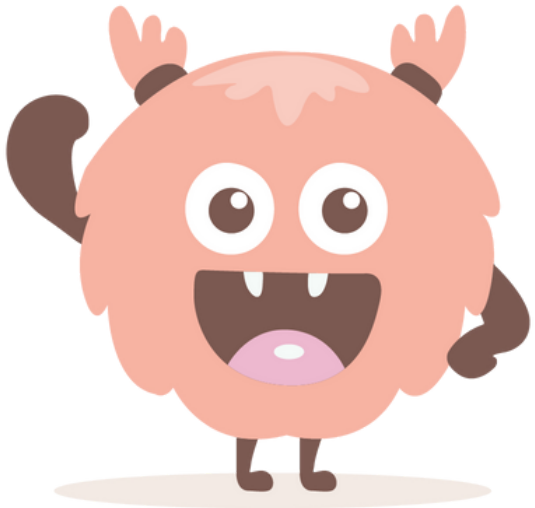

Record Form

Solve each word problem. Remember to show your work.

Are you finished? Practice 10 word problems at **www.mathwordproblems.com**.

You can play a math game afterward!

A.	E.	I.	M.
B.	F.	J.	N.
C.	G.	K.	O.
D.	H.	L.	P.

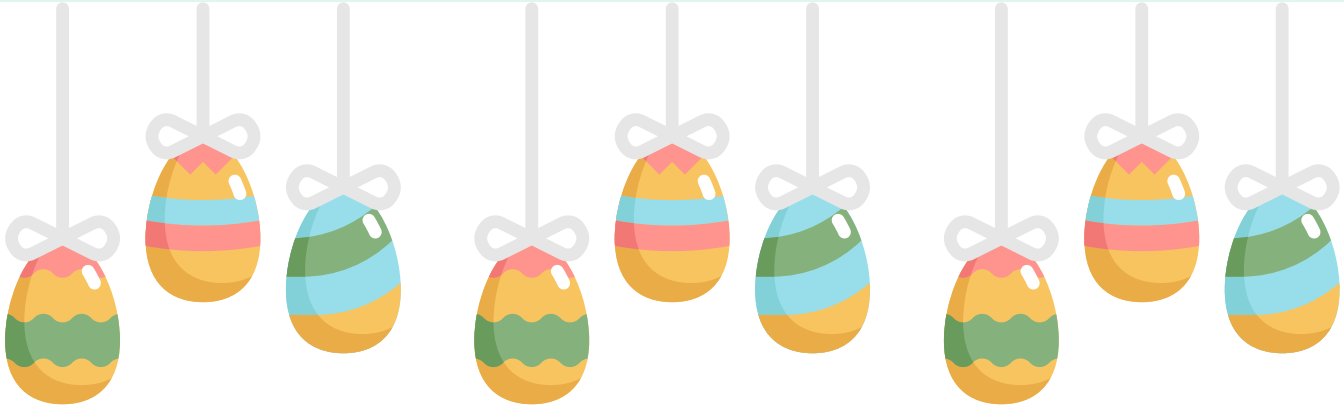

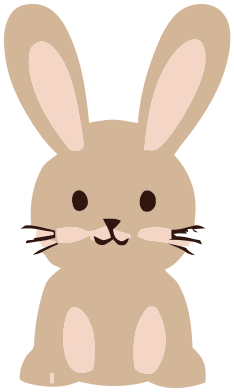

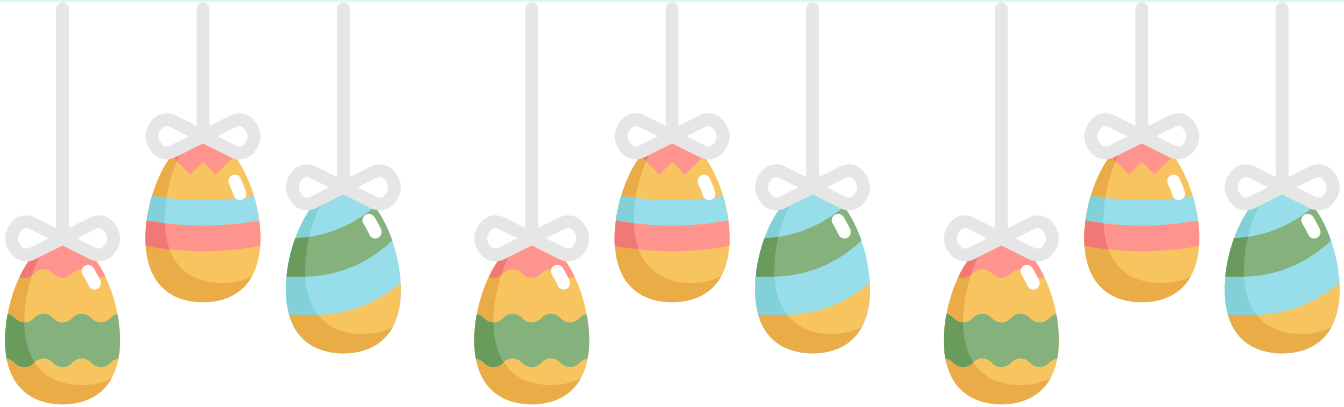

A. The Easter Bunny has 240 eggs and needs to share them equally between 4 people. How many eggs does each person get?

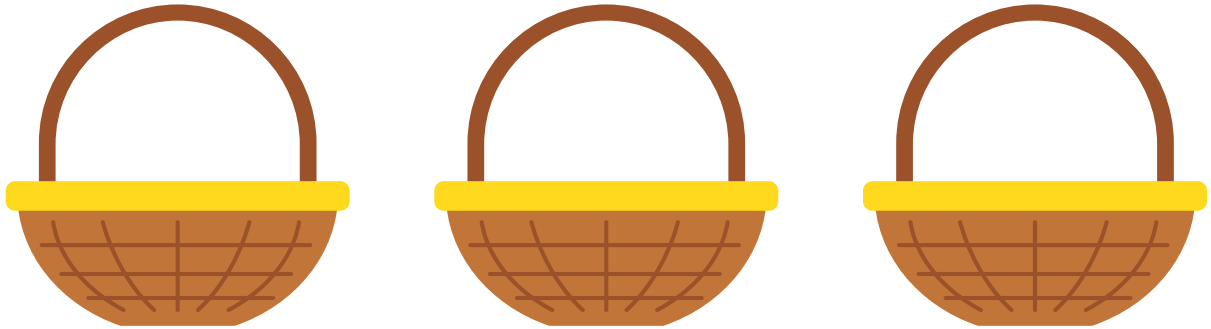

B. The Easter Bunny divides 120 Easter eggs into 3 baskets. How many Easter eggs should there be in each basket?

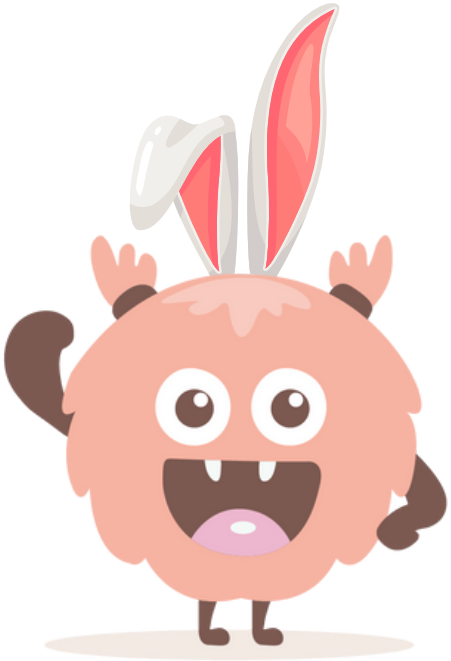

C. Olly is going to share 400 of his Easter eggs with his 5 friends. How many Easter eggs are they going to get each?

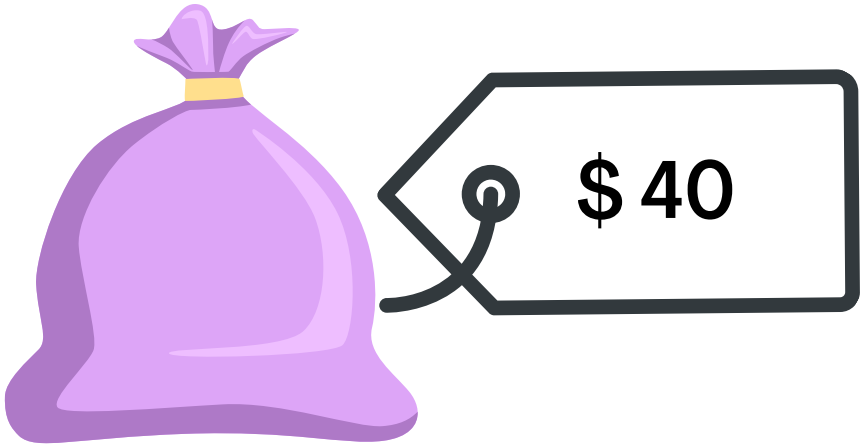

D. A bag of golden Easter eggs costs $40. Liam buys 8 of them. How much money should he pay?

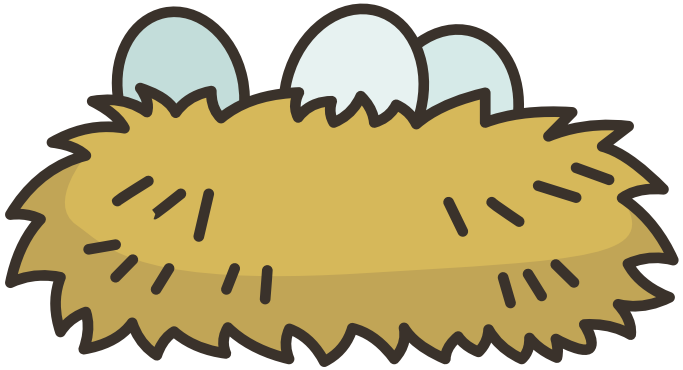

E. The chicken pen held 60 chickens. Each chicken lays 3 eggs. How many eggs do the chickens lay altogether?

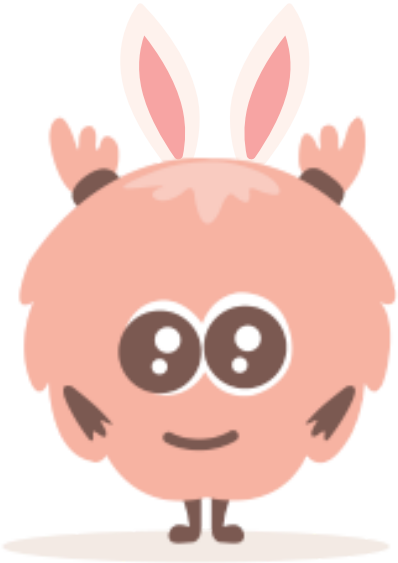

F. Owen has 242 Easter eggs. His friend Noah has twice as many Easter eggs. How many Easter eggs does Noah have?

G. 280 + 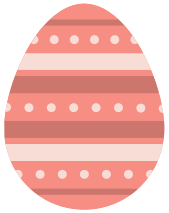 = 620

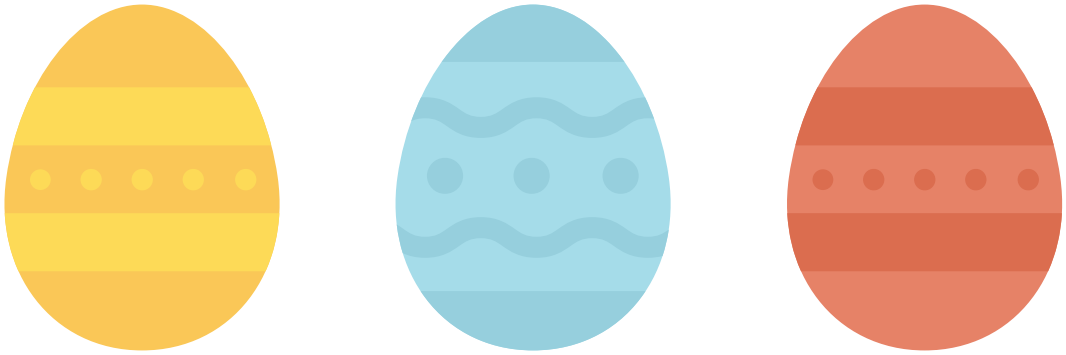

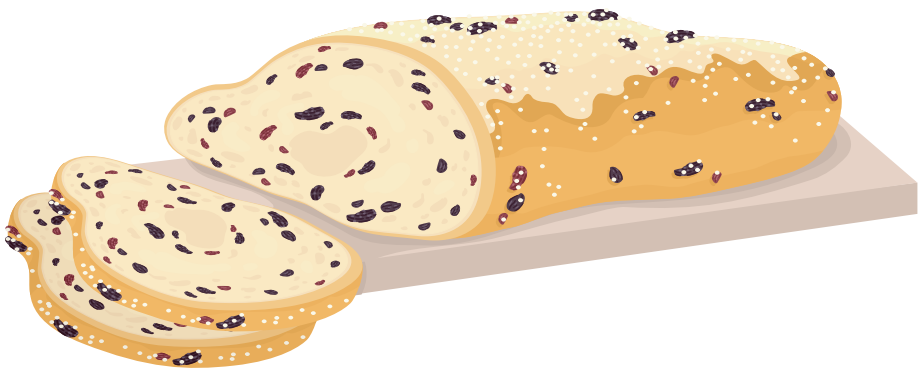

H. Olivia has 240 red, 50 yellow, and 165 blue Easter eggs. How many Easter eggs does she have in total?

I. Oliver cuts Easter bread for breakfast. He cuts 40 loaves of bread into 7 slices. How many slices are there together?

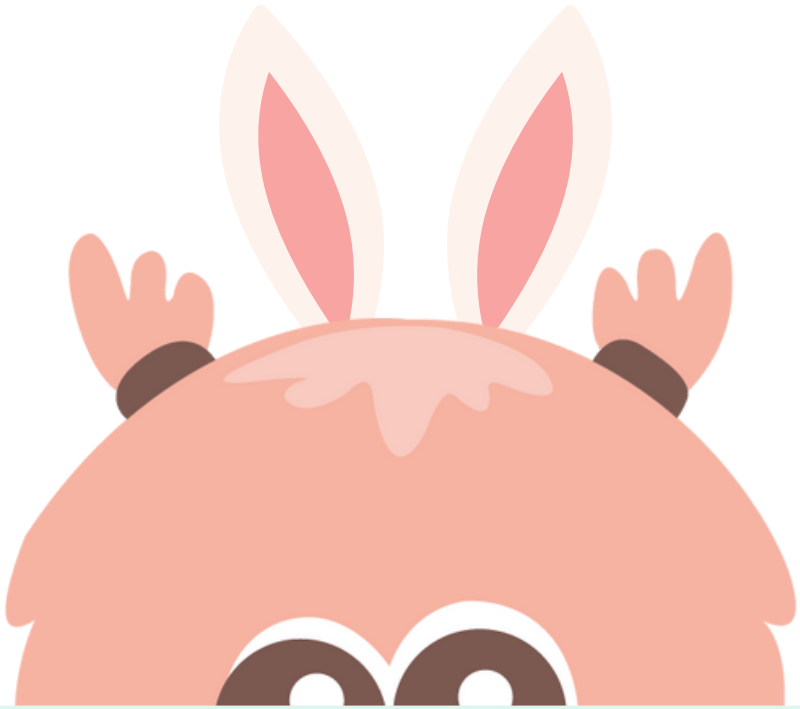

J. William has 380 Easter eggs. He finds 425 more.
How many Easter eggs is that together?

K. 340 + 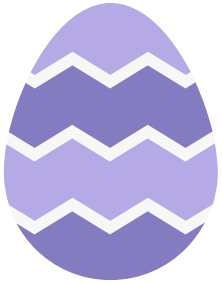 = 900

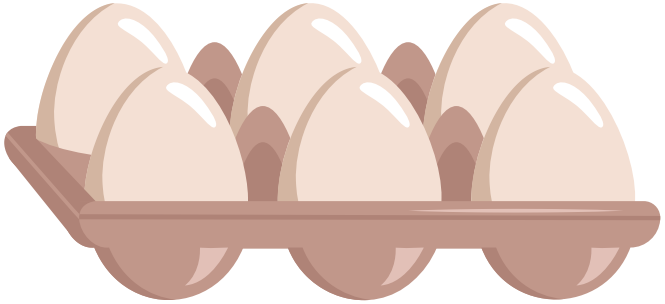

L. Henry has 240 eggs. He puts 6 eggs in a box.
How many boxes can Henry fill?

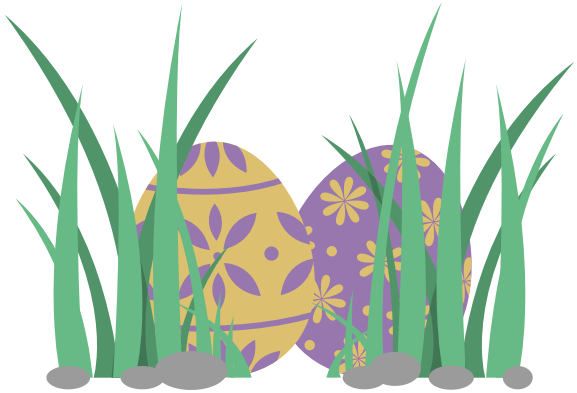

M. The Easter Bunny has 333 eggs to hide around the garden.
He wants to hide them in three groups.
How many eggs will be in each group?

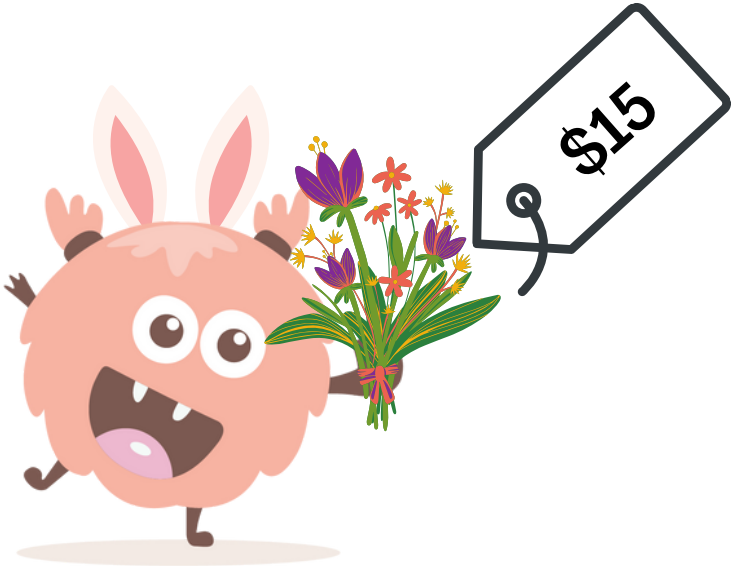

N. Sophia buys 12 flower bouquets.
Each flower bouquet costs $15.
How much money should Sophia pay?

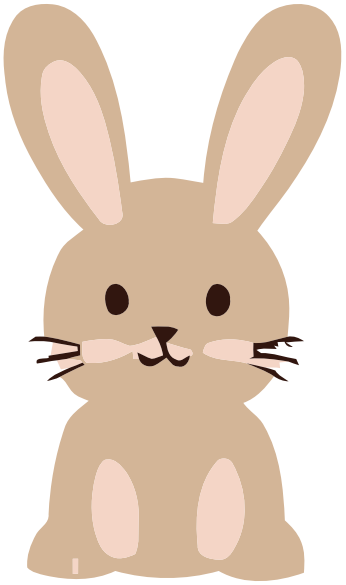

O. Mia has 215 chocolate Easter eggs. She eats 38.
How many chocolate Easter eggs does she have left?

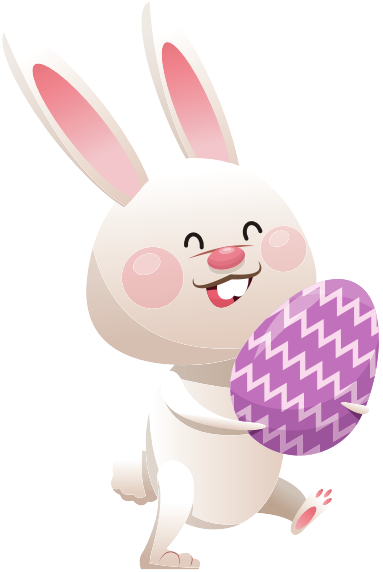

P. Charlotte has 346 chocolate eggs in her basket.
She eats half of them. How much eggs does she have left?

MATH WORD PROBLEMS

Find me at

Teachers Pay Teachers

Thank you for downloading.
I hope this recourse is fun and engaging for your students!

All our materials are FREE!